Fraction Models

What fraction is shown in each model?

1.

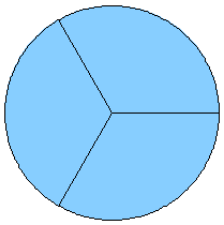

2.

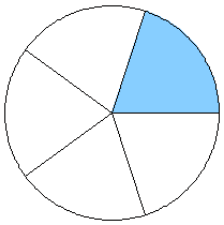

3.

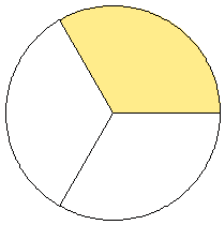

4.

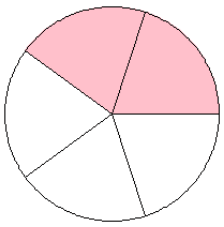

5.

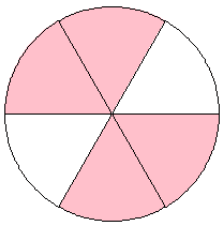

6.

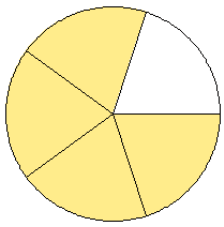

7.

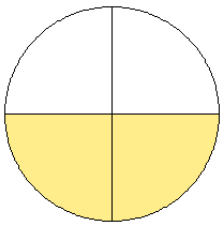

8.

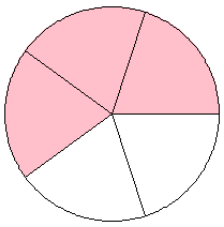

9.

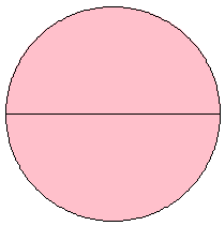

10.

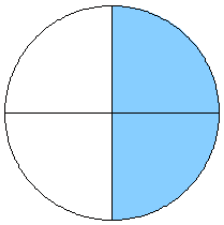

11.

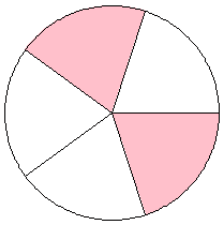

12.

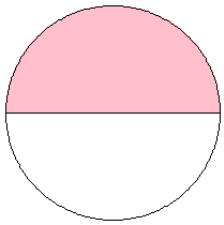

Fraction Models Answers

What fraction is shown in each model?

1.

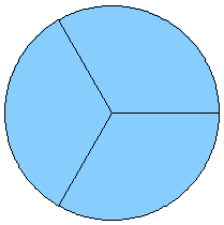

$=\frac{3}{3}$

2.

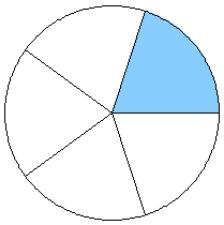

$=\frac{1}{5}$

3.

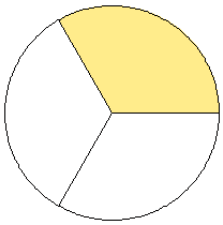

$=\frac{1}{3}$

4.

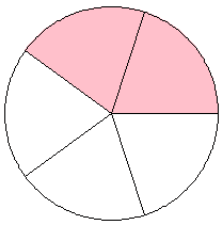

$=\frac{2}{5}$

5.

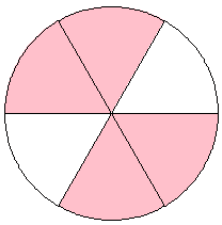

$=\frac{4}{6}$

6.

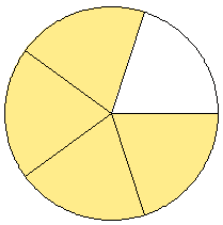

$=\frac{4}{5}$

7.

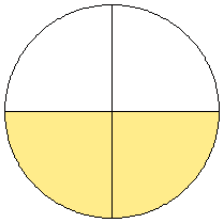

$=\frac{2}{4}$

8.

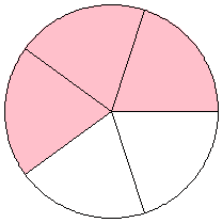

$=\frac{3}{5}$

9.

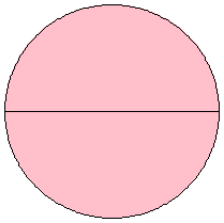

$=\frac{2}{2}$

10.

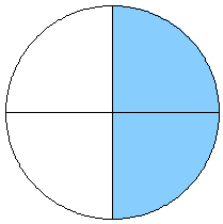

$=\frac{2}{4}$

11.

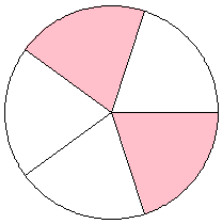

$=\frac{2}{5}$

12.

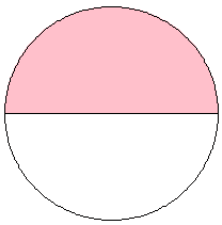

$=\frac{1}{2}$