# Modeling Thirds

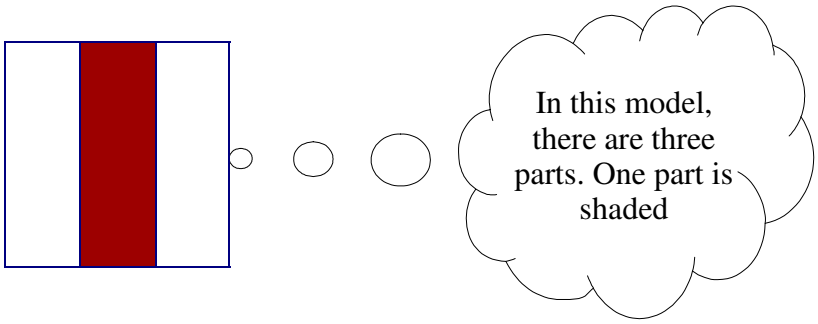


$\frac{1}{3}$ part shaded
parts

For each model, write a fraction that describes it.

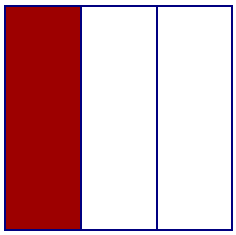 ____

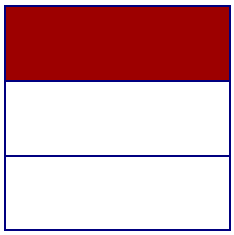 ____

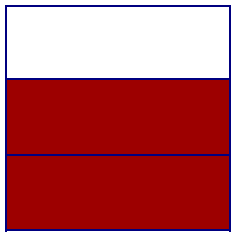 ____

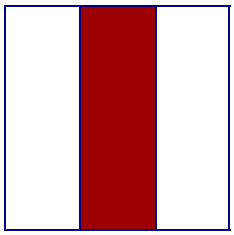 ____

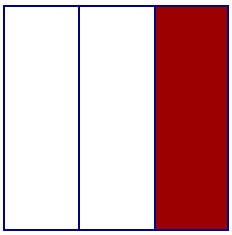 ____

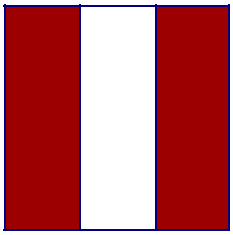 ____

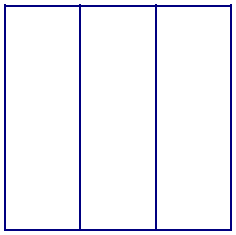 ____

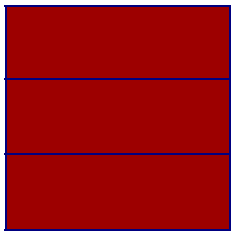 ____

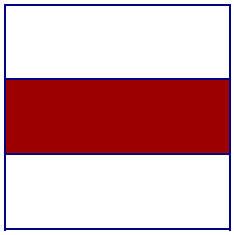 ____

# Modeling Thirds Answers

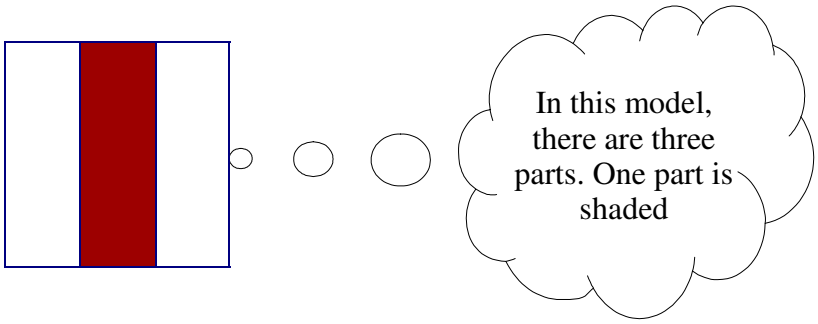


$\frac{1}{3}$ part shaded
parts

For each model, write a fraction that describes it.

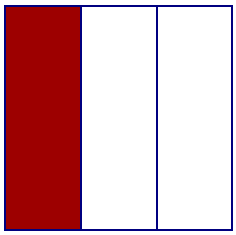

$\frac{1}{3}$

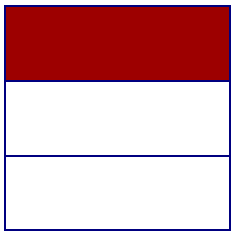

$\frac{1}{3}$

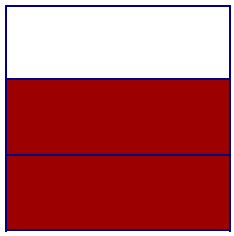

$\frac{2}{3}$

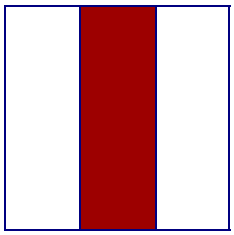

$\frac{1}{3}$

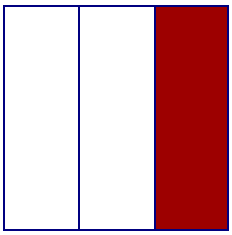

$\frac{1}{3}$

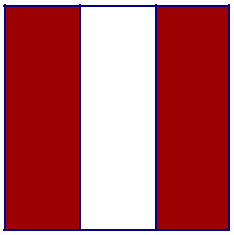

$\frac{2}{3}$

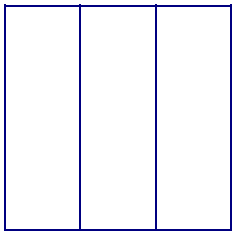

$\frac{0}{3}$

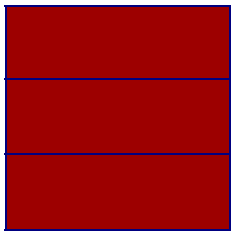

$\frac{3}{3}$

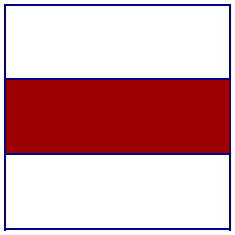

$\frac{1}{3}$