Modeling Halves

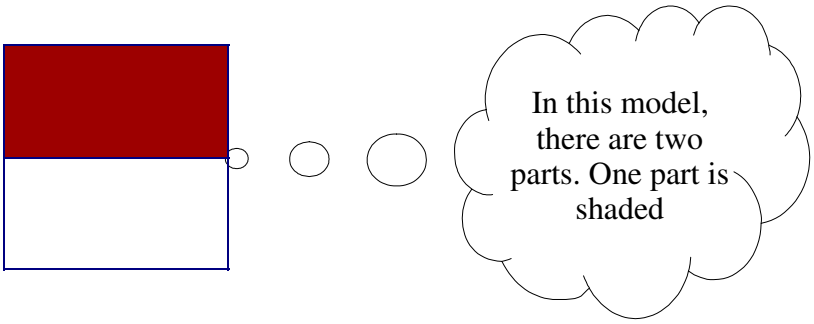

$\frac{1}{2}$ part shaded
parts

For each model, write a fraction that describes it.

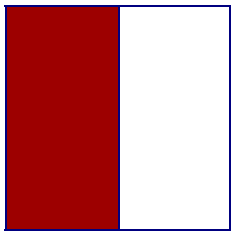

___

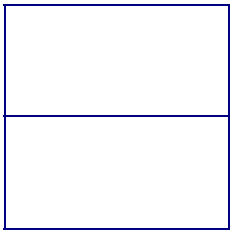

___

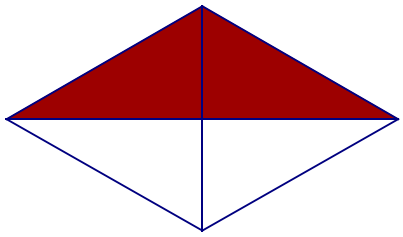

___

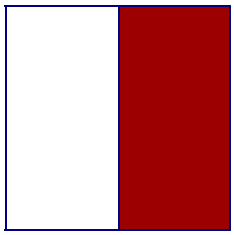

___

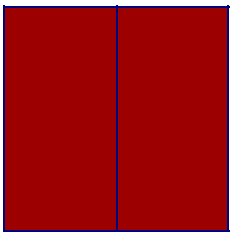

___

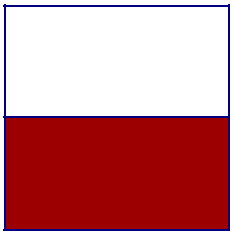

___

Modeling Halves Answers

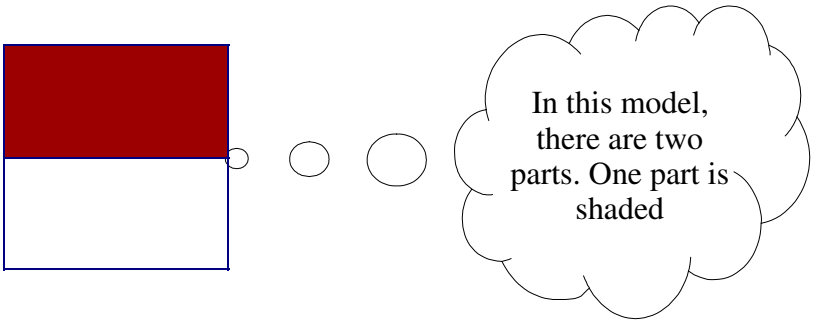

$\frac{1}{2}$ part shaded
parts

For each model, write a fraction that describes it.

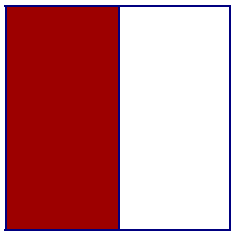

$\frac{1}{2}$

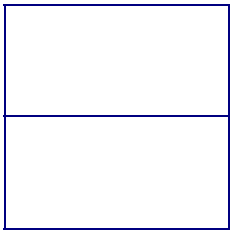

$\frac{0}{2}$

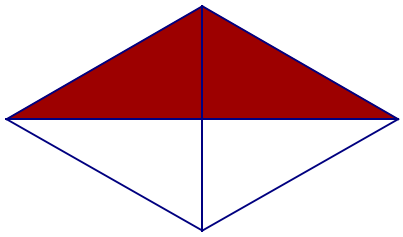

$\frac{1}{2}$

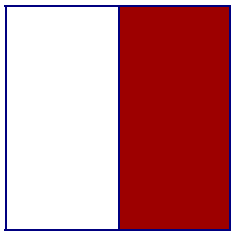

$\frac{1}{2}$

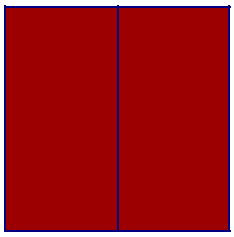

$\frac{2}{2}$

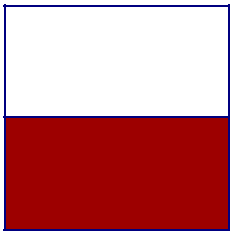

$\frac{1}{2}$